NUMEROS MENORES QUE 10

1.

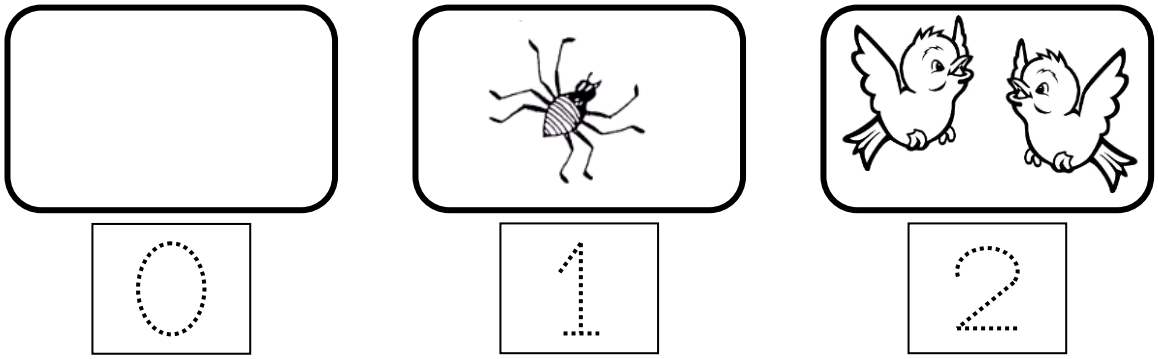

Observa y completa:

0 1 2

cero uno dos

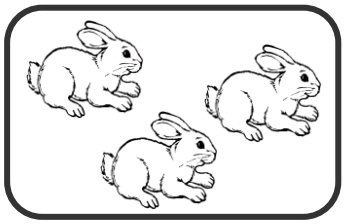

3

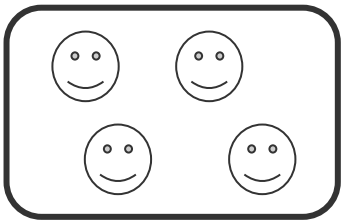

4

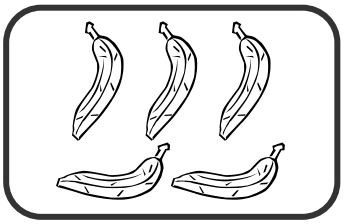

5

tre

cuat

cin

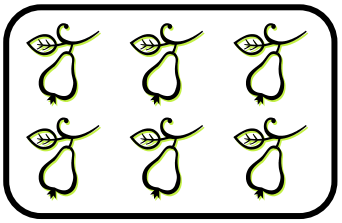

6

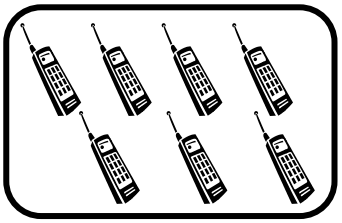

7

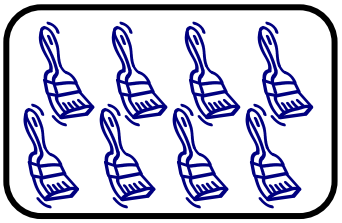

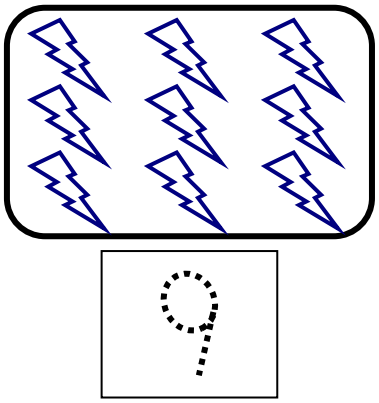

8

sei

sie

och

nueve nueve nueve

Cuenta y escribe el número de elementos que representa cada grupo:

5	
	seis
1	
	cuatro
0	
	tres
9	
	siet
2	
	ocho

Tarea para la…

1. **Unir con una línea los números y su escritura correspondiente.**

2	tres	0	Cinco
4	dos	7	Cero
6	nueve	1	Ocho
3	seis	8	Uno
9	cuatro	5	Siete

2.

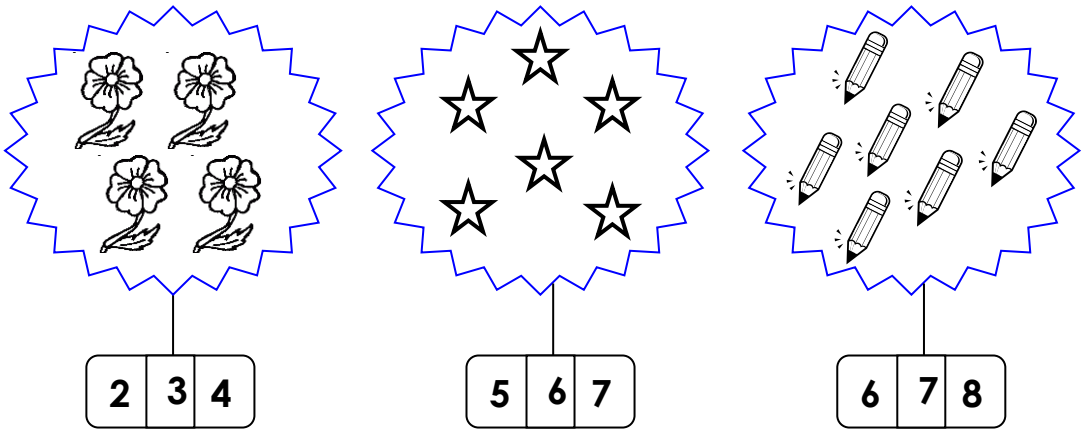

Colorea de rojo el número correcto.

3.

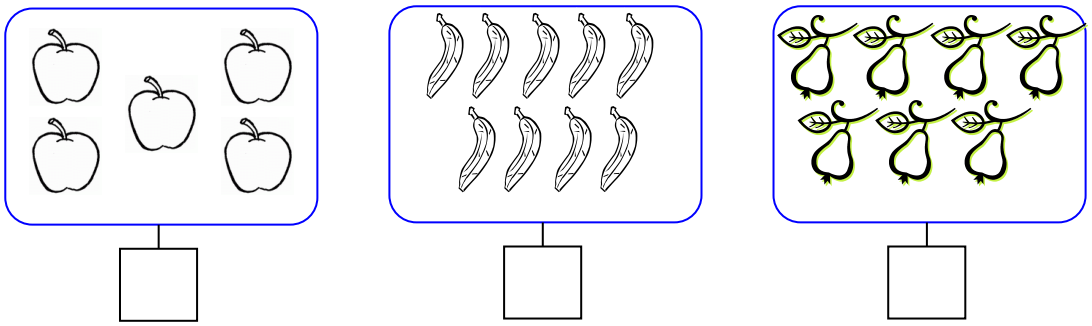

Escribe el número respectivo.