EL CUADRADO

El cuadrado es un polígono que tiene 4 ángulos rectos y 4 lados congruentes (las medidas de sus lados son iguales).

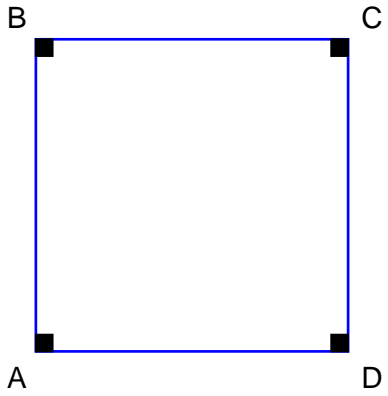

Los puntos A, B, C y D se llaman vértices.

Se tienen 2 diagonales que son $\overline{AC}$ y $\overline{BD}$.

Sus lados son $\overline{AB}$, $\overline{BC}$, $\overline{CD}$ y $\overline{DA}$ Conteo de Cuadrados

¿Cuántos cuadrados hay en cada figura?

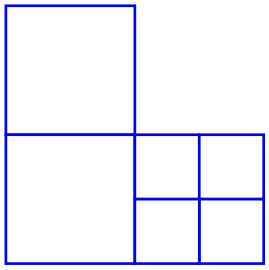

RESOLUCIÓN

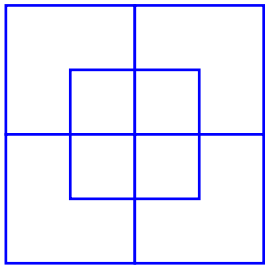

RESOLUCIÓN

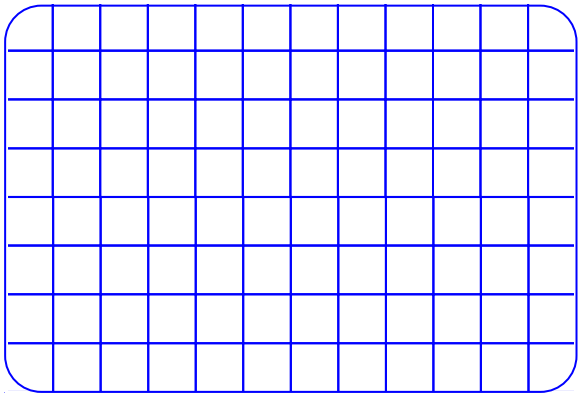

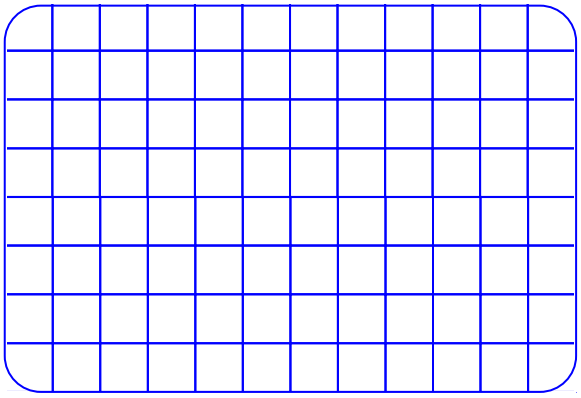

TRABAJANDO EN EL AULA

¿Cuántos cuadrados hay en cada figura?

1.

A 10
B 13
C 11
D 12
E 14

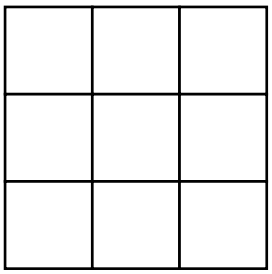

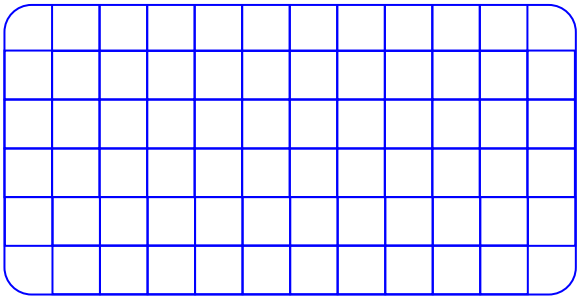

2.

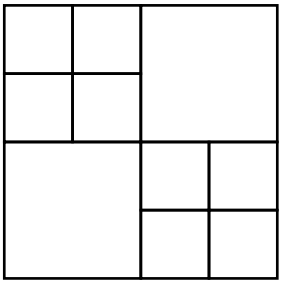

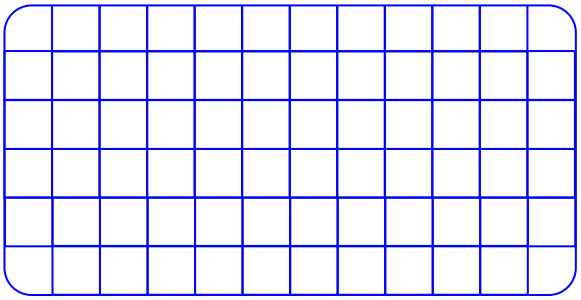

A 10
B 13
C 15
D 14
E 12

3.

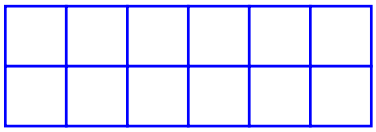

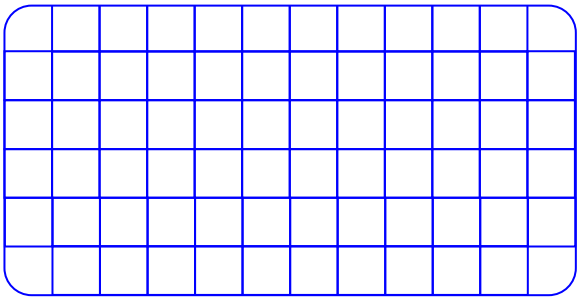

A 15
B 16
C 17
D 18
E 14

4.

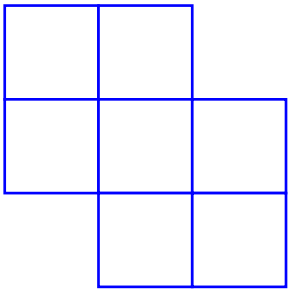

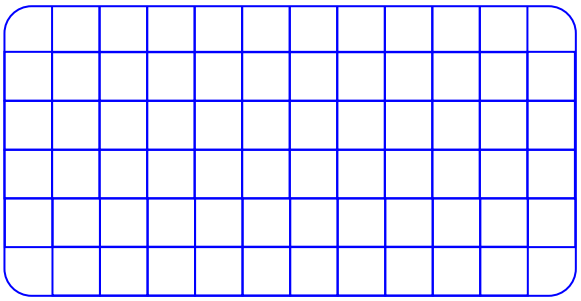

A 10
B 6
C 7
D 11
E 9

5.

A 8

B 9

C 10

D 11

E 12

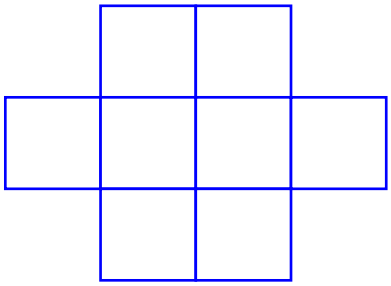

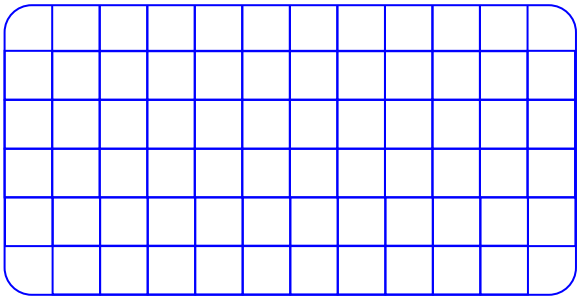

6.

A 9

B 10

C 8

D 7

E 6

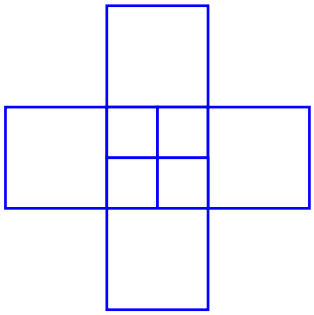

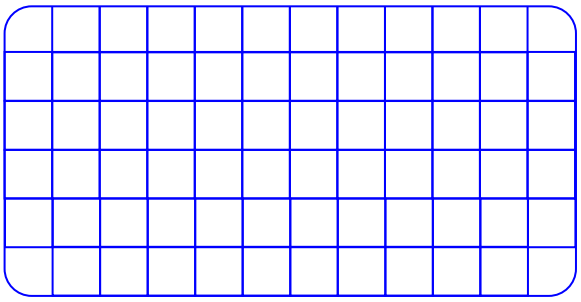

7.

A 15

B 16

C 19

D 18

E 17

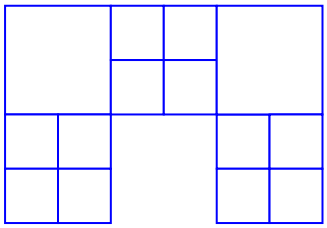

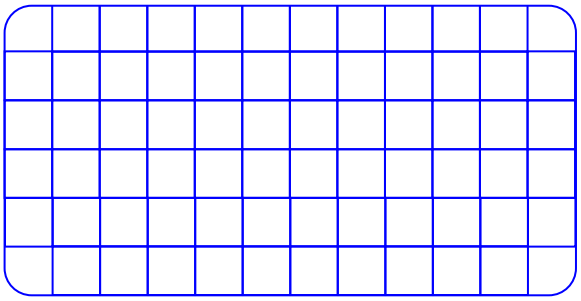

8.

A 7

B 8

C 9

D 10

E 11

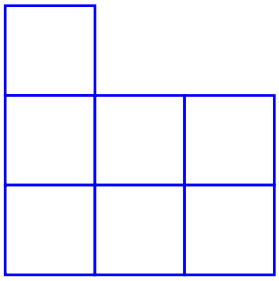

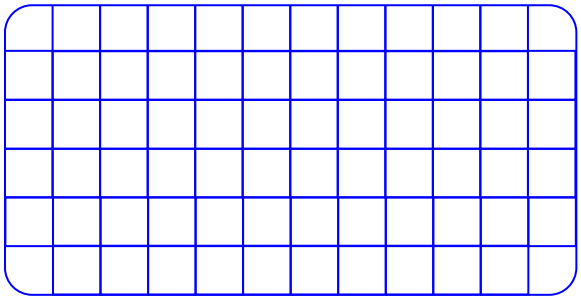

9.

A 12

B 13

C 14

D 15

E 16

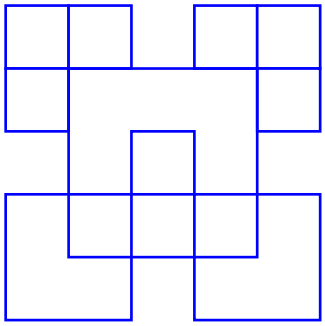

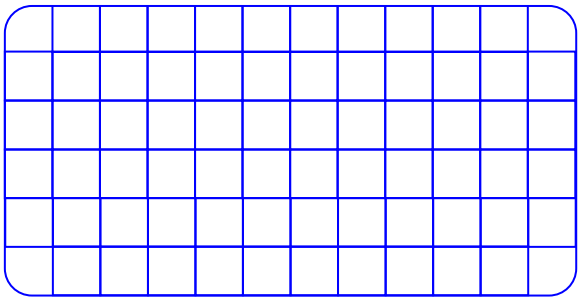

10.

A 18

B 17

C 20

D 19

E 16

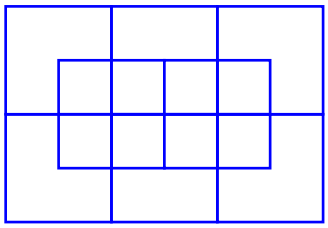

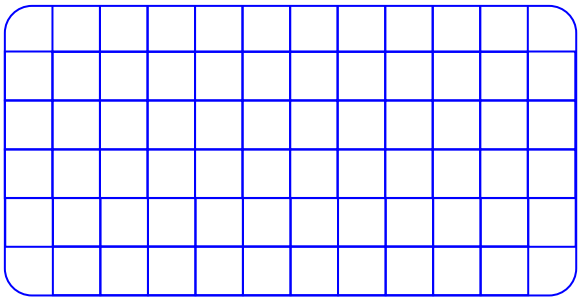

TAREA PARA MI…

¿Cuántos cuadrados hay en la figura?

1.

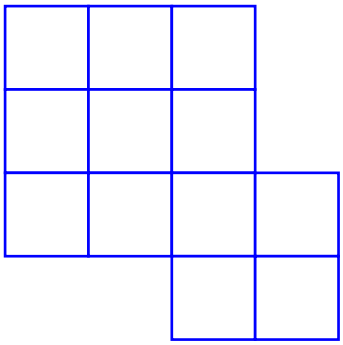

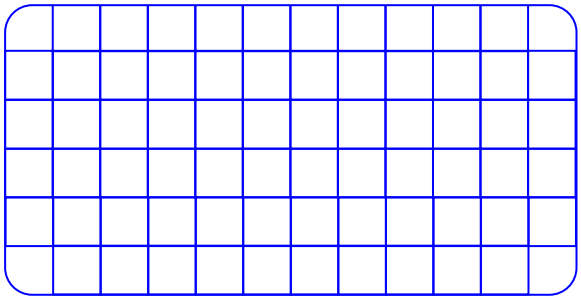

2.

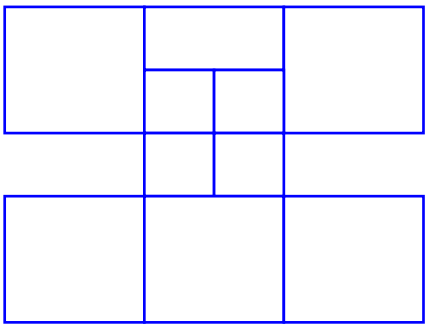

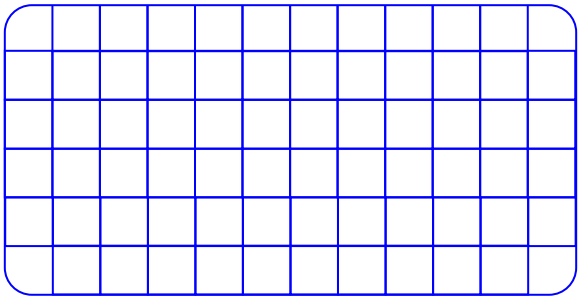

3.

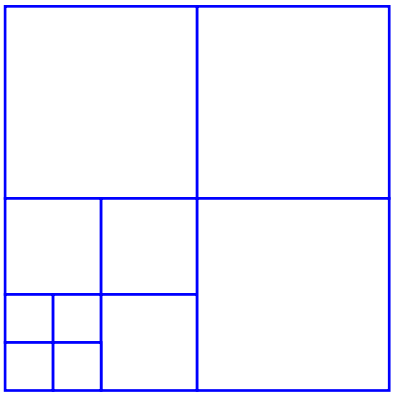

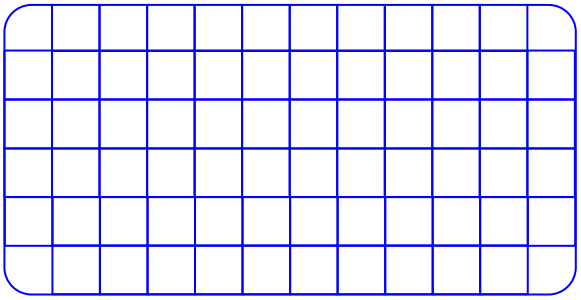

4.

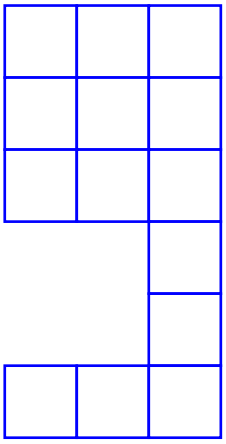

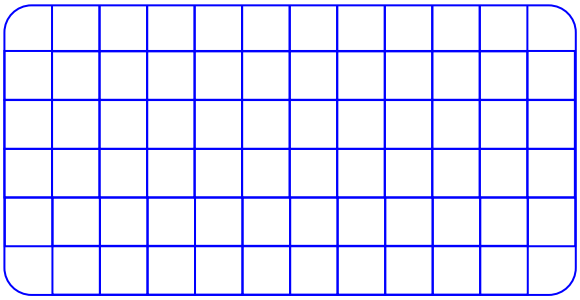

5.

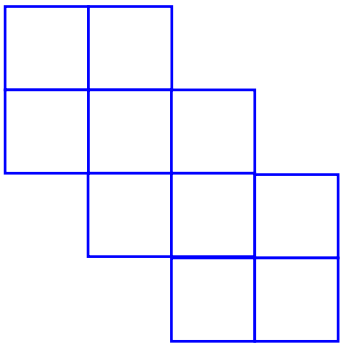

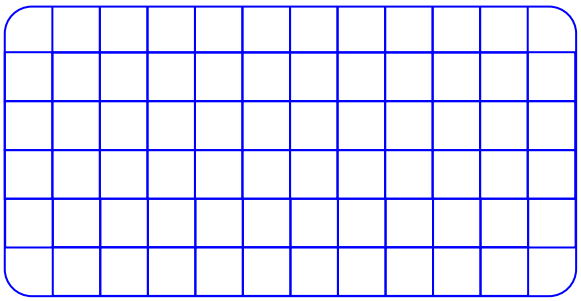