DISTRIBUCIONES GRAFICAS

1.

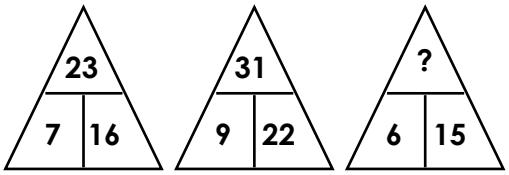

¿Qué número falta?

Solución:

2.

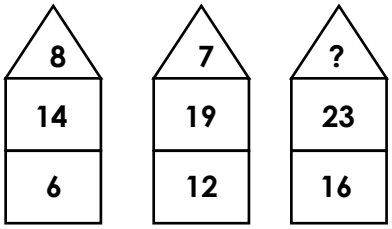

Halla el número que falta

Solución:

3.

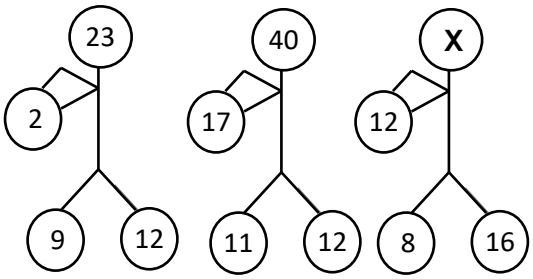

Halla "X"

Solución:

4.

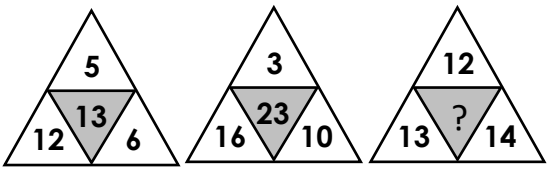

El número que falta es:

Solución:

5. Escribe es el número que falta

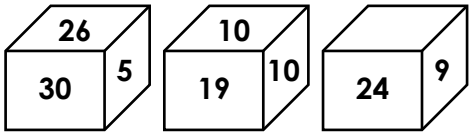

Solución:

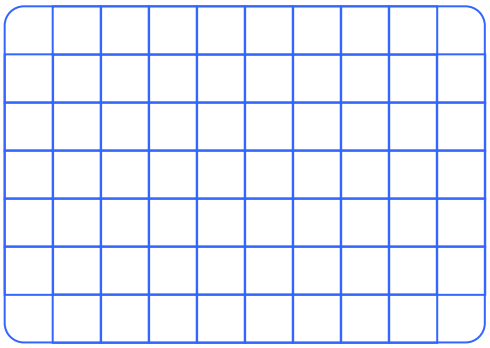

6. Calcula el valor de:

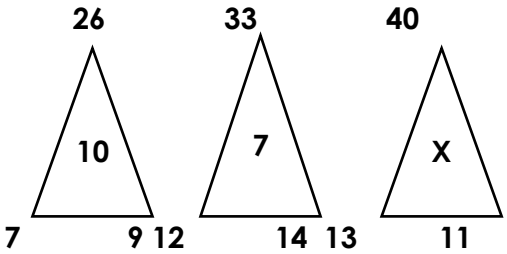

Solución:

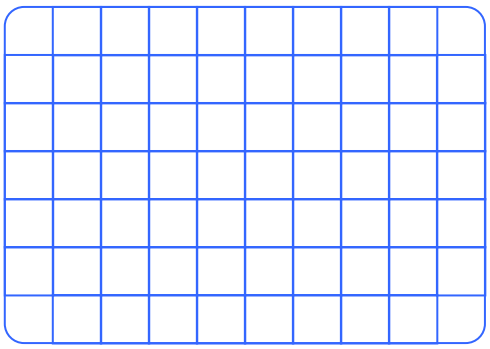

7.

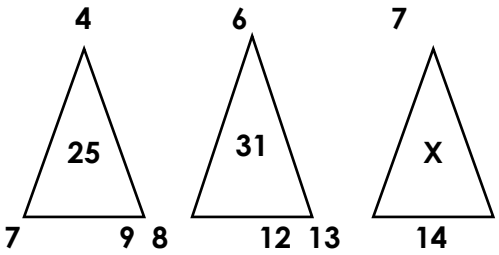

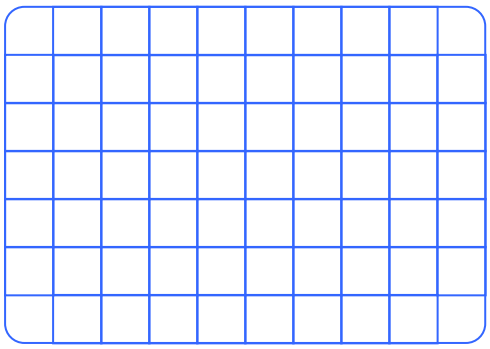

¿Cuál es el valor de X?

A) 20 B) 28 C) 39

D) 26 E) 29

8.

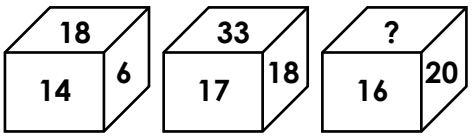

Escribe es el número que falta

A) 36 B) 35 C) 33

D) 32 E) 34

9.

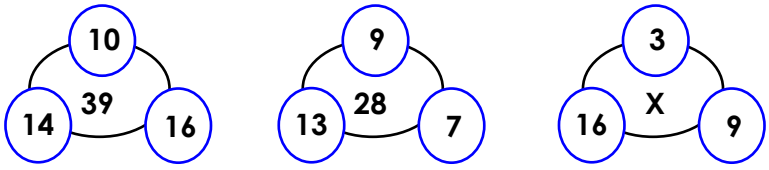

Calcula el valor de X.

A) 12

B) 24

C) 27

D) 16

E) 28

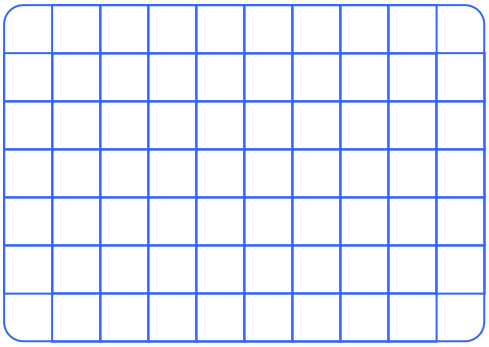

10.

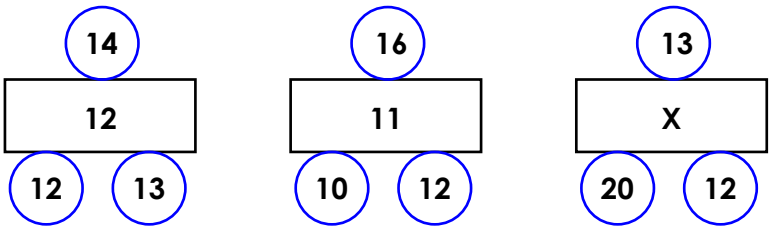

Calcula el valor de X.

A) 12

B) 9

C) 14

D) 10

E) 18

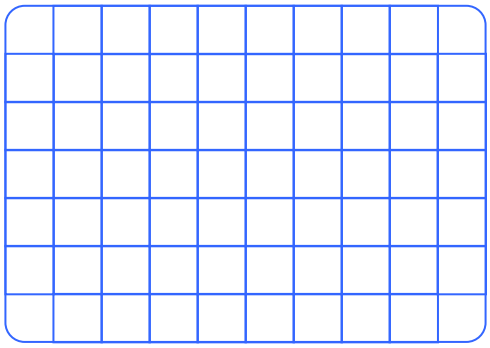

TAREA PARA MI…

1.

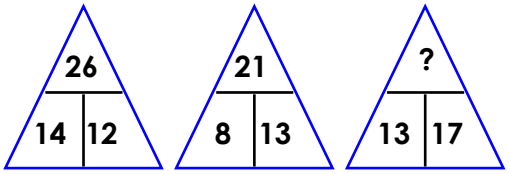

¿Qué número falta?

A) 18 B) 17 C) 14

D) 22 E) 30

2.

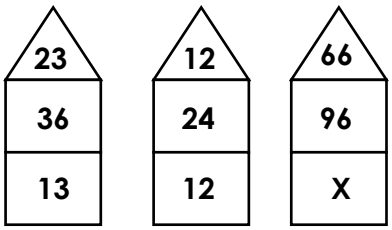

Halla "x":

A) 40 B) 60 C) 51

D) 18 E) 30

3.

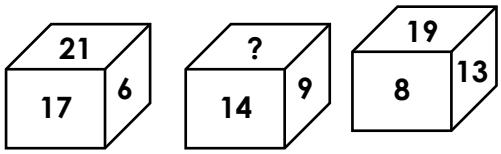

Escribe es el número que falta

A) 28

B) 29

C) 26

D) 22

E) 21

4.

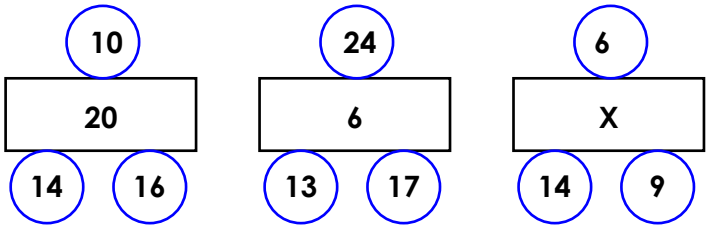

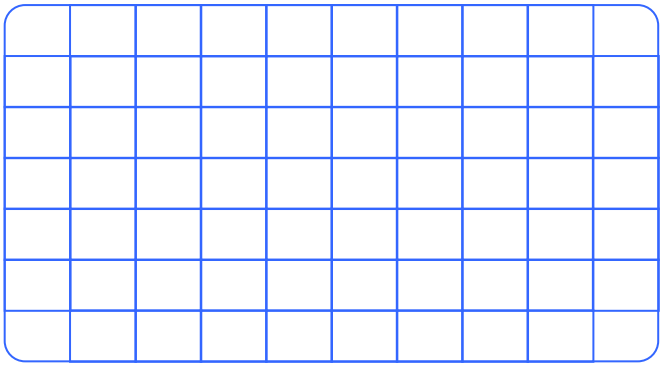

Calcula el valor de X:

A) 3

B) 4

C) 17

D) 2

E) 5

5.

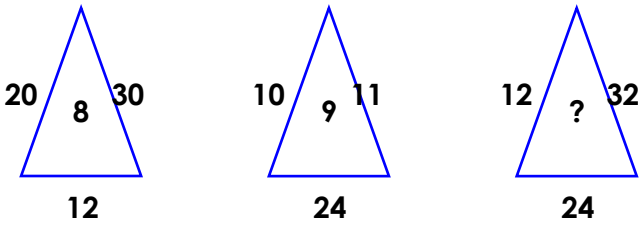

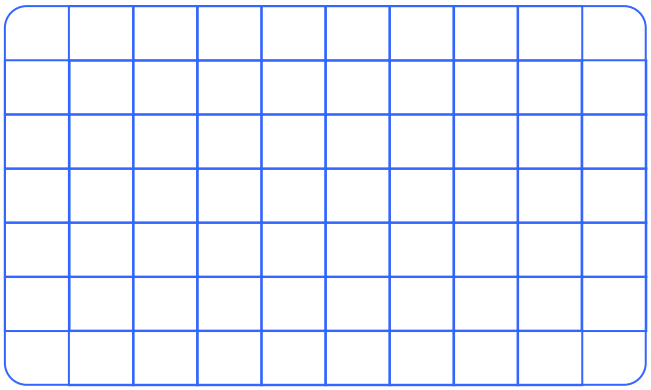

Halla el número que falta:

A) 11

B) 22

C) 13

D) 14

E) 15